Legal English Innovation SAS
NIT 901054423-2
BOGOTÁ, COLOMBIA

IELTS LISTENING SIMULATION VOL.2

CHOOSE THE RIGHT ANSWER

SECTION 1 (1-10)

Questions 1-5

Complete the following information using **NO MORE THAN THREE WORDS AND/OR NUMBERS** for each gap.

Surname	1 _____
Given name	Sharon
Address	2 Evergren, Tipton, TP3 4MB
Date of birth	3 1956
Type of membership	annual
Amount due	4 _____ £
Credit card number	4673 9702 0361
Expiry date	5 _____

Questions 6-9

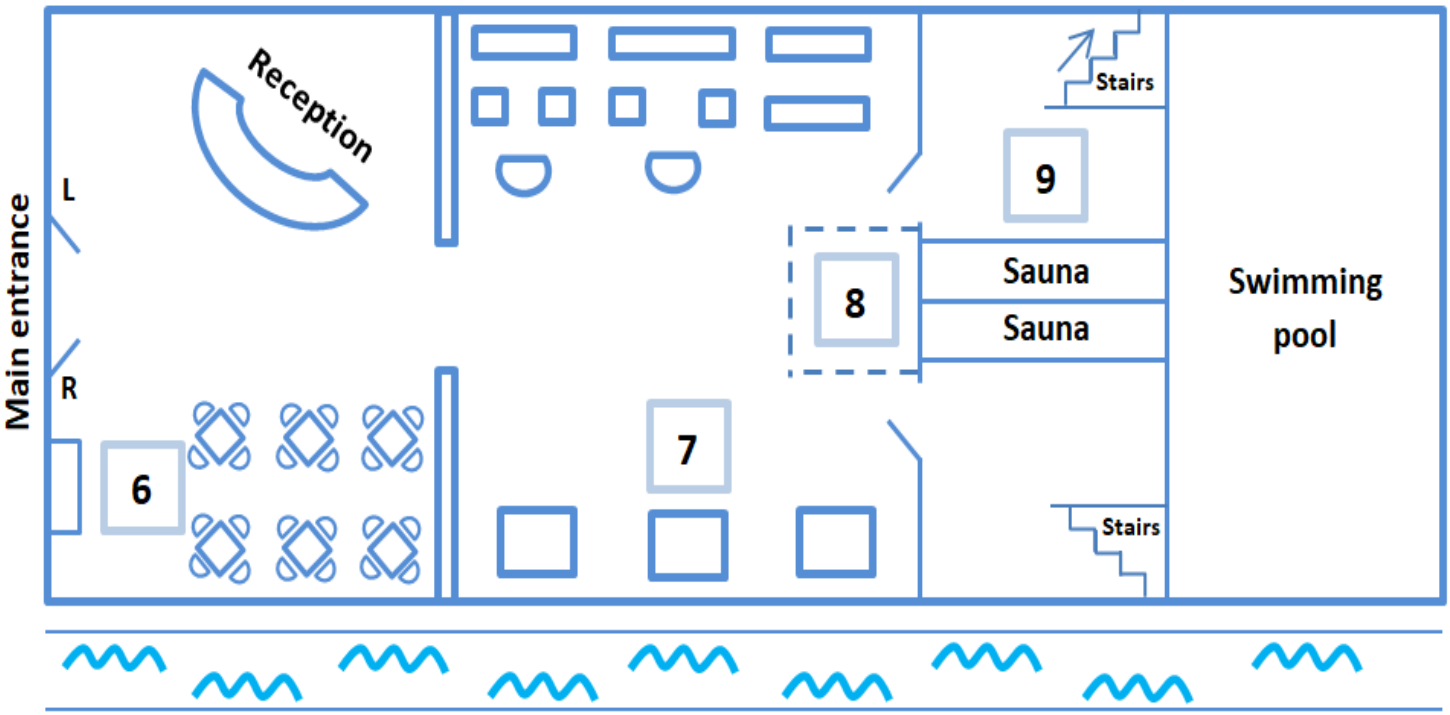

Label the diagram of the gym, using **FOUR** of the following six labels.
Write the appropriate letter in the correct space on your answer sheet.

LABELS

A free weights area B ladies' changing area C men's changing area	D refreshment area E treadmills F various machines

6 *Click me!*

7 *Click me!*

8 *Click me!*

9 *Click me!*

Question 10

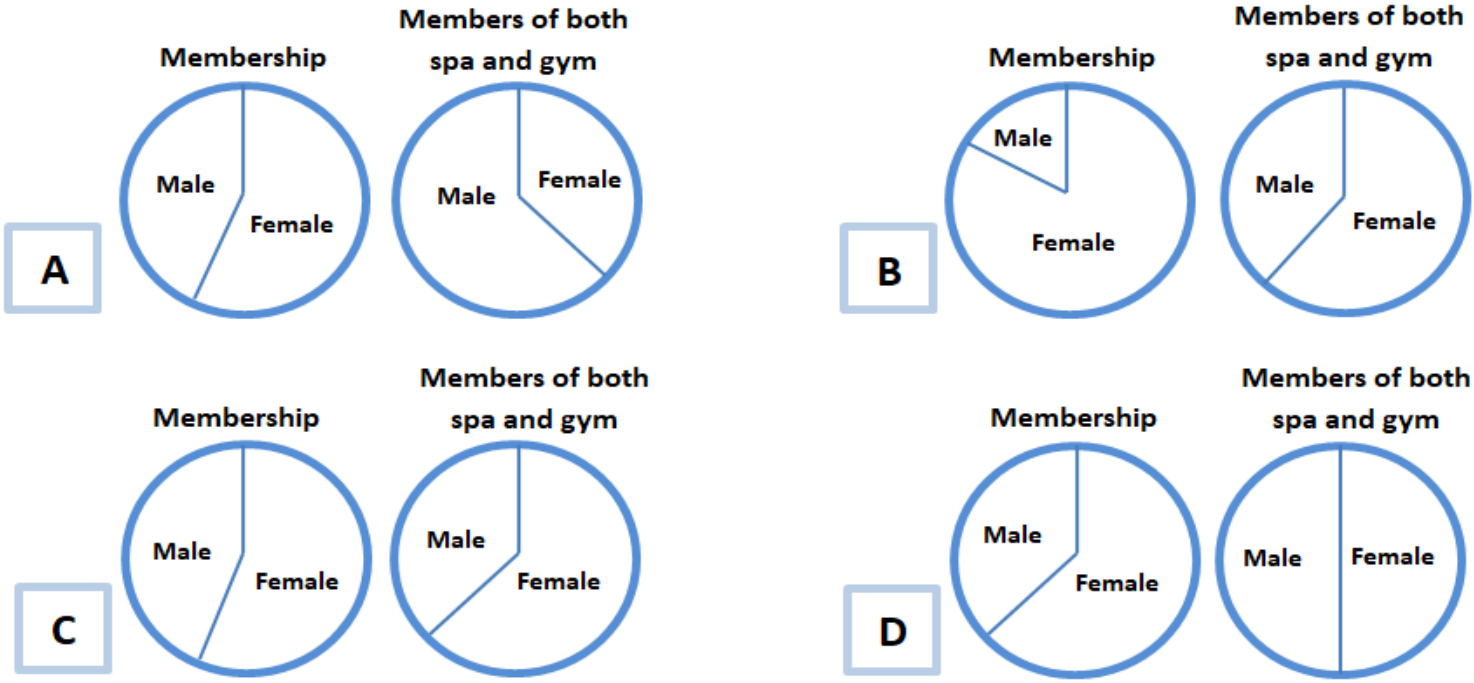

Decide which pair of pie charts illustrate the membership of the gym and spa and write the appropriate letter on your answer sheet.

10 *Click me!*

SECTION 2 (11-20)

Questions 11 and 12

Complete the following sentences using **NO MORE THAN TWO WORDS** for each gap.

11 The university has produced a _____ to inform students about the different accommodation options available.

12 All catered and self-catered accommodation is close to the _____

Legal English Innovation SAS
NIT 901054423-2
BOGOTÁ, COLOMBIA

Questions 13-16

In boxes 13 -16 on your answer sheet, write

A if the statement applies to catered accommodation

B if the statement applies to self-catered accommodation

C if the statement applies to private accommodation

D if the statement is not mentioned at all by the accommodation officer

13 Meals are included in the rent. *Click me!*

14 This is the best accommodation for people who want to choose when they eat. *Click me!*

15 Most students live in this kind of accommodation. *Click me!*

16 This is the most expensive type of accommodation. *Click me!*

Questions 17-20

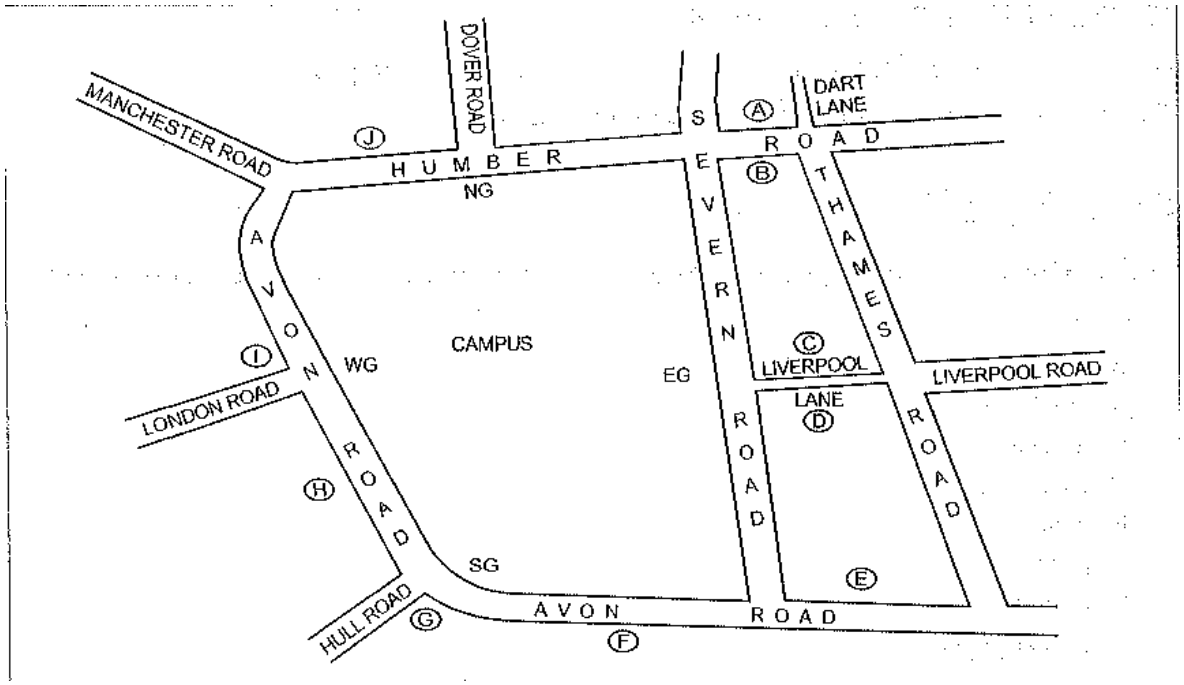

Decide which letter on the map (A - J) shows the location of each of the following university halls of residence.

17 Malvern Halls - *Click me!*

18 Grampian Halls - *Click me!*

19 Brecon Halls - *Click me!*

20 Sperrin Halls - *Click me!*

Legal English Innovation SAS
NIT 901054423-2
BOGOTÁ, COLOMBIA

SECTION 3 (21-30)

Questions 21-24

Answer the questions using **NO MORE THAN THREE WORDS** for each answer.

21 When did Jenny arrive at the university? _____

22 What is Tom going to study? _____

23 What is Jenny going to study? _____

24 What two items have the students been given? _____

Questions 25-27

Complete the following sentences using **NO MORE THAN TWO WORDS AND/OR NUMBERS** for each gap.

25 Tom's Halls of Residence is named _____.

26 Tom's accommodation is a _____ from the campus.

27 Jenny's accommodation is near the campus, close to the _____.

Questions 28-30

Decide which **THREE ITEMS** Jenny needs to buy and write the appropriate letters on your answer sheet in any order.

- ☐ A binders
- ☐ B notebooks
- ☐ C notepaper
- ☐ D paperclips
- ☐ E pencils
- ☐ F pens
- ☐ G primer
- ☐ H printer paper

SECTION 4 (31-40)

Question 31

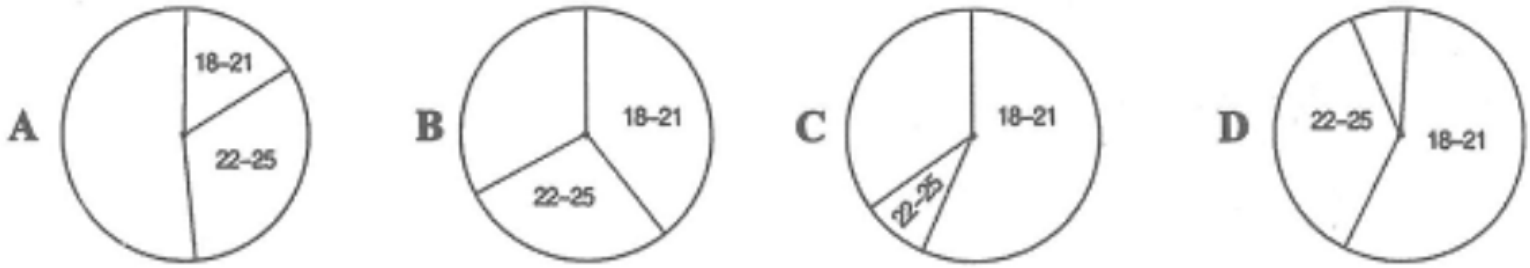

Which pie chart shows the ages of the Asian students surveyed?

31 *Click me!*

Question 32

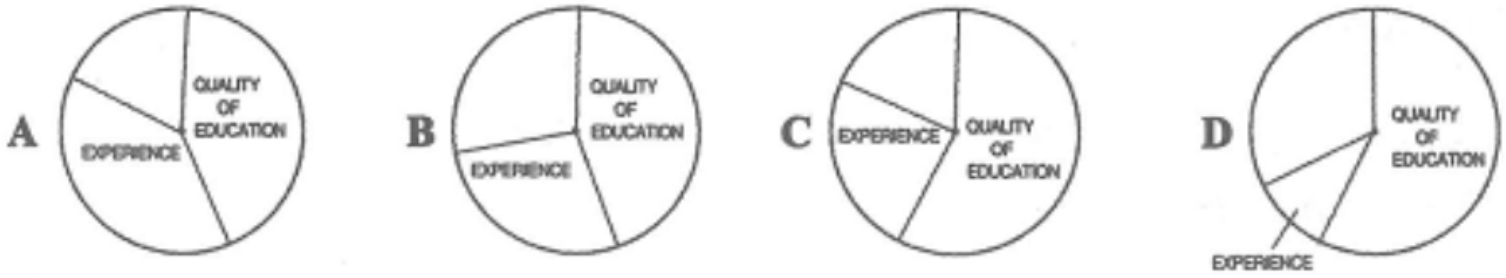

Which pie chart shows the main reasons Asian students wanted to study abroad?

32 *Click me!*

Legal English Innovation SAS
NIT 901054423-2
BOGOTÁ, COLOMBIA

Question 33

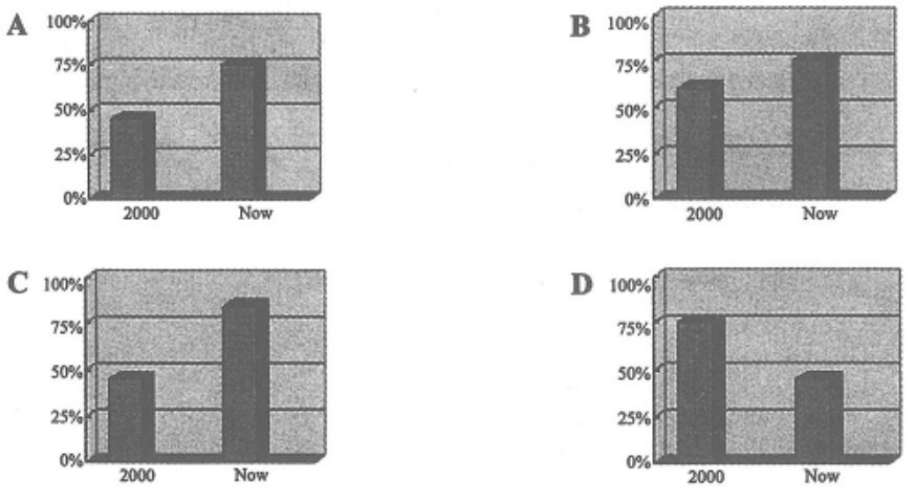

Which bar chart shows the percentage of Asian students who made Australia their first choice destination?

33 *Click me!*

Questions 34 and 35

Answer the following questions using **A NUMBER** for each answer.

34 Approximately how many foreign students enrolled in Australia in the year 2000? _____

35 How much did Australia's education exports rise by last year? _____

Questions 36-40

Complete the following sentences using **NO MORE THAN TWO WORDS OR NUMBERS** for each gap.

36 It became harder to get a _____ for the USA after September 11.

37 _____ of Asian students gave lower study fees as a reason for choosing Australia.

38 Asian students rank Australia number _____ in terms of educational quality.

39 _____ programmes are unlikely to reduce the number of students going abroad in the near future.

40 Asian students are increasingly using _____ to help arrange their studies abroad.